3. SINIF

MATEMATİK DERSİ 20. HAFTA ÇALIŞMA KAĞIDI

- Aşağıdaki kesirlerin ifade ettiği kadar alanı boyayalım.

$\frac{1}{2}$

$\frac{2}{4}$

$\frac{3}{6}$

$\frac{3}{4}$

$\frac{3}{6}$

$\frac{7}{8}$

$\frac{5}{6}$

$\frac{5}{8}$

$\frac{3}{10}$

$\frac{6}{10}$

$\frac{7}{10}$

$\frac{10}{10}$

- Aşağıdaki şekillerin boyalı kısımlarının ifade ettiği kesirleri yazalım.

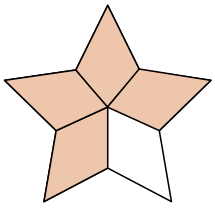

$\frac{4}{5}$

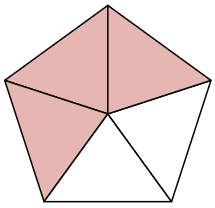

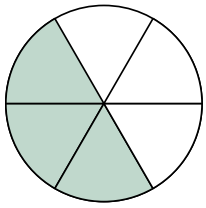

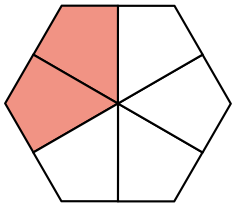

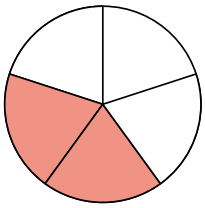

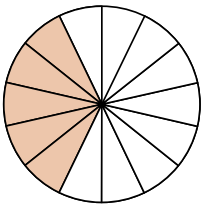

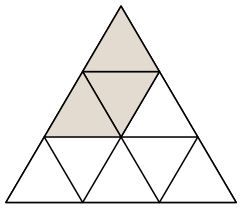

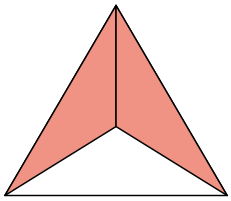

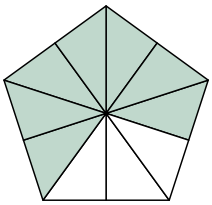

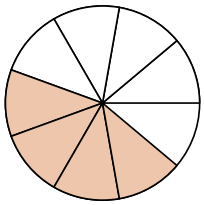

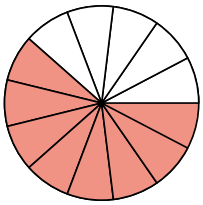

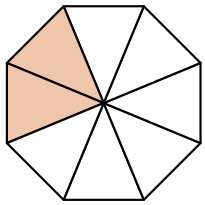

- Aşağıdaki şekillerin boyalı kısımlarının ifade ettiği kesirleri yazalım.

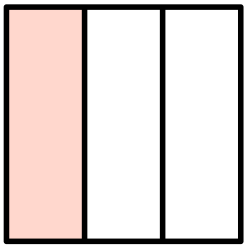

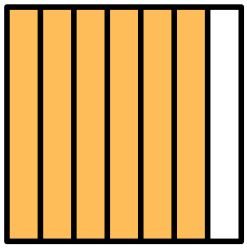

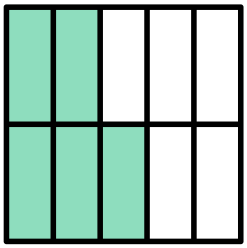

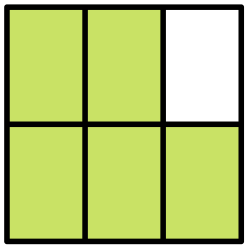

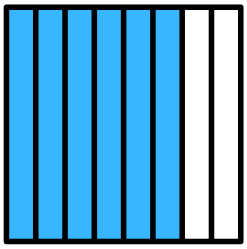

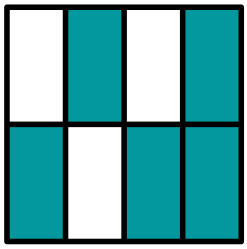

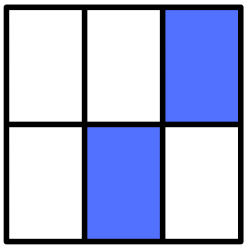

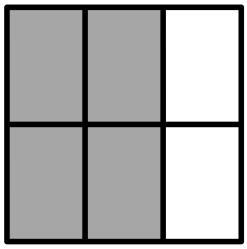

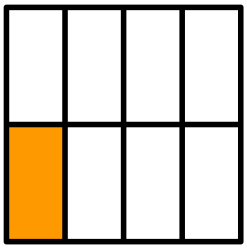

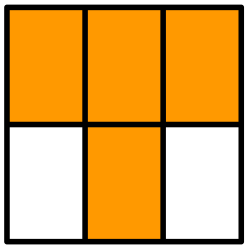

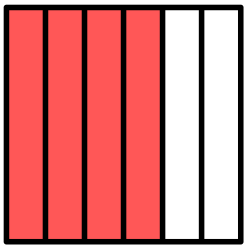

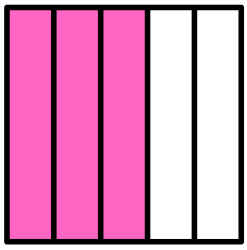

- Aşağıdaki şekillerin boyalı kısımlarının ifade ettiği kesirleri yazalım.

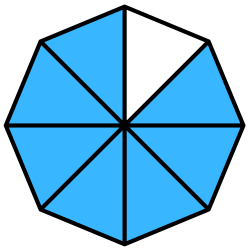

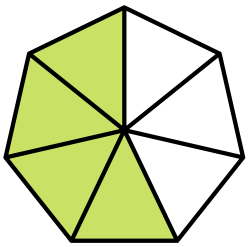

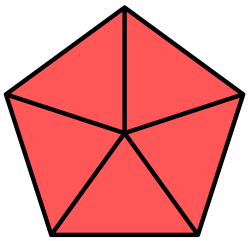

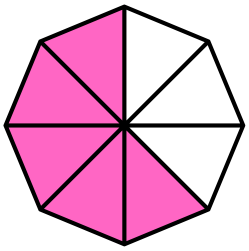

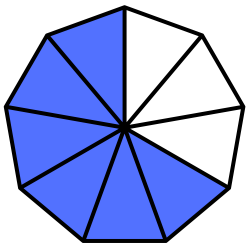

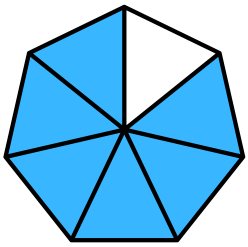

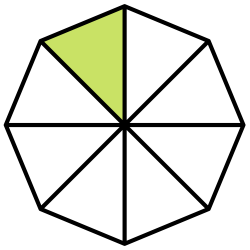

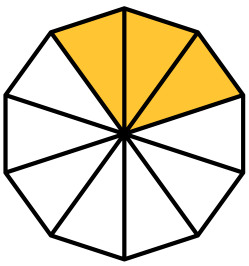

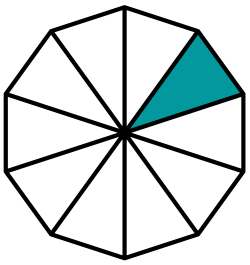

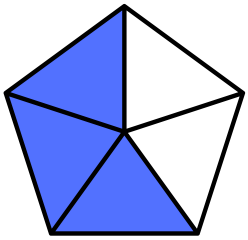

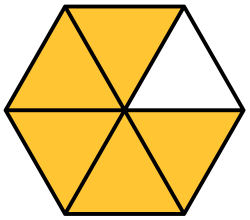

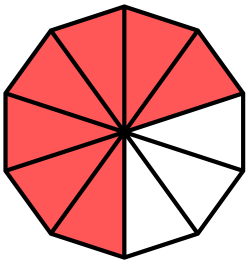