# ONA KADAR OLAN SAYILARI KAVRAMA-2

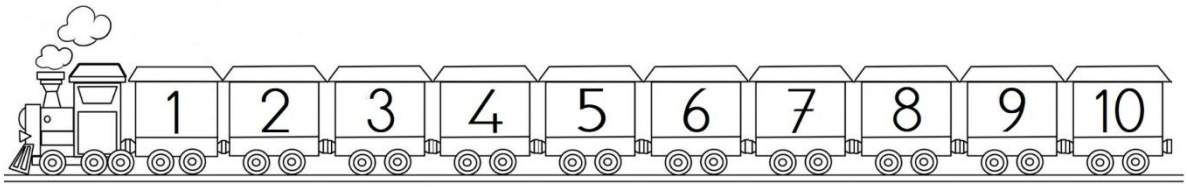

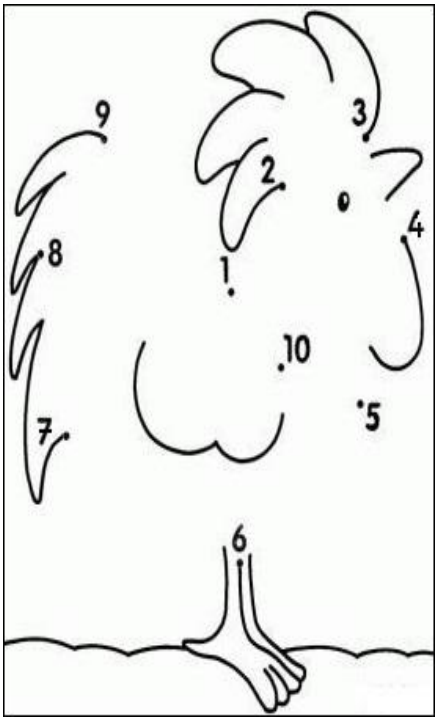

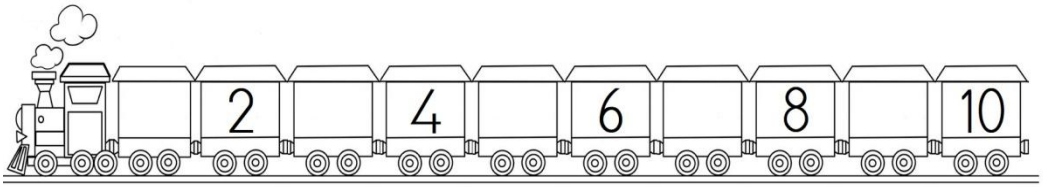

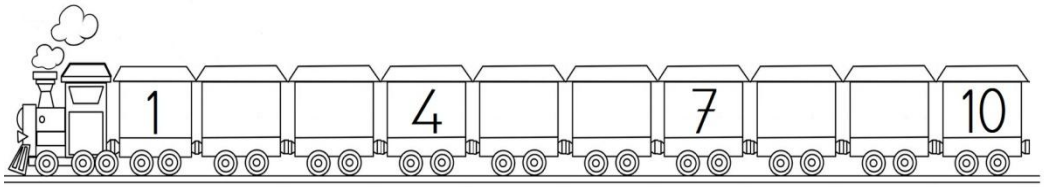

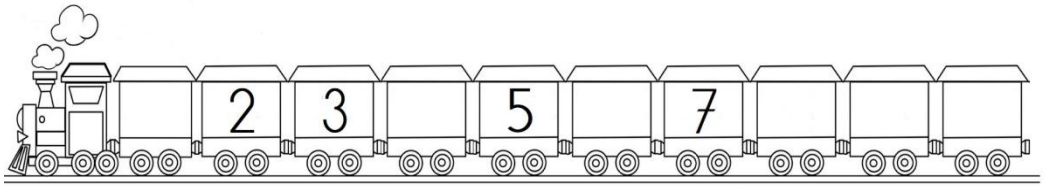

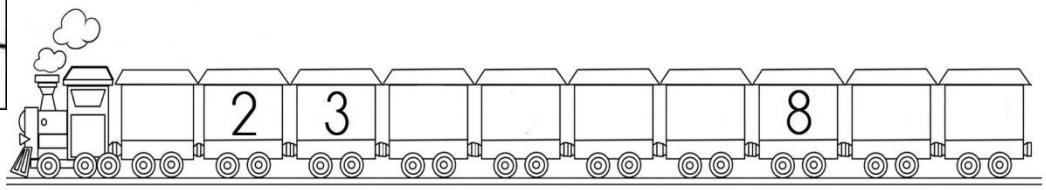

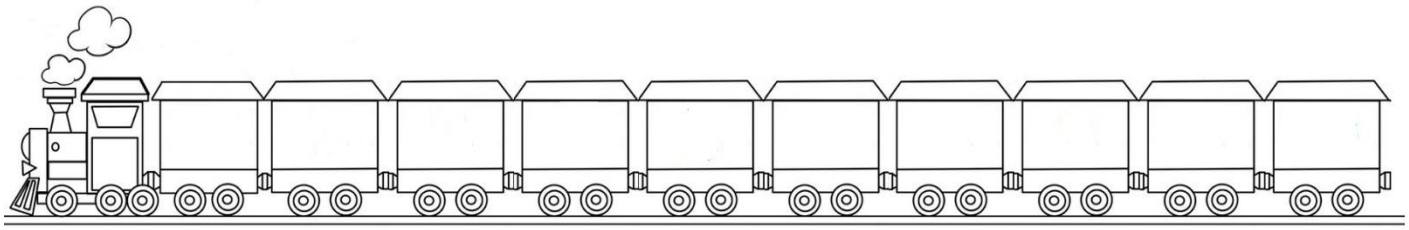

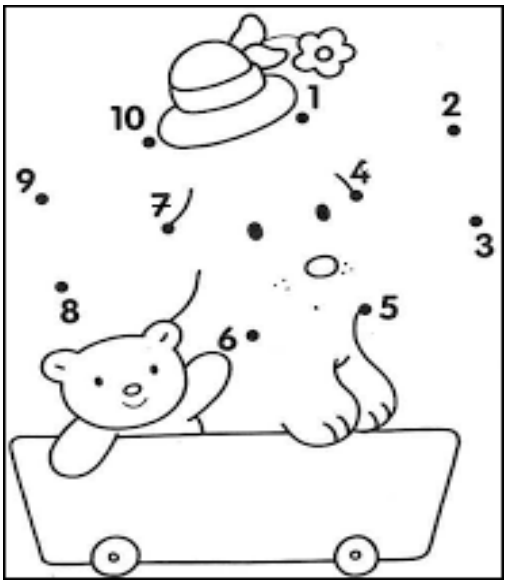

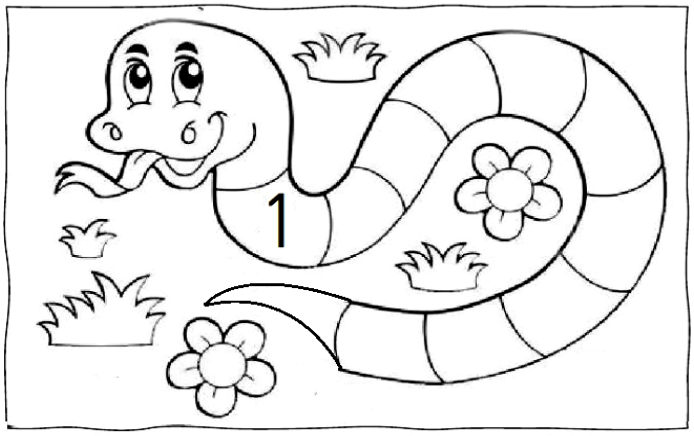

Vagonlara birer ritmik saymaya göre uygun sayıları yazalım.

| | | | | | | | | | |
|---|---|---|---|---|---|---|---|---|---|
| 1 | 2 | 3 | 4 | 5 | 6 | 7 | 8 | 9 | 10 |

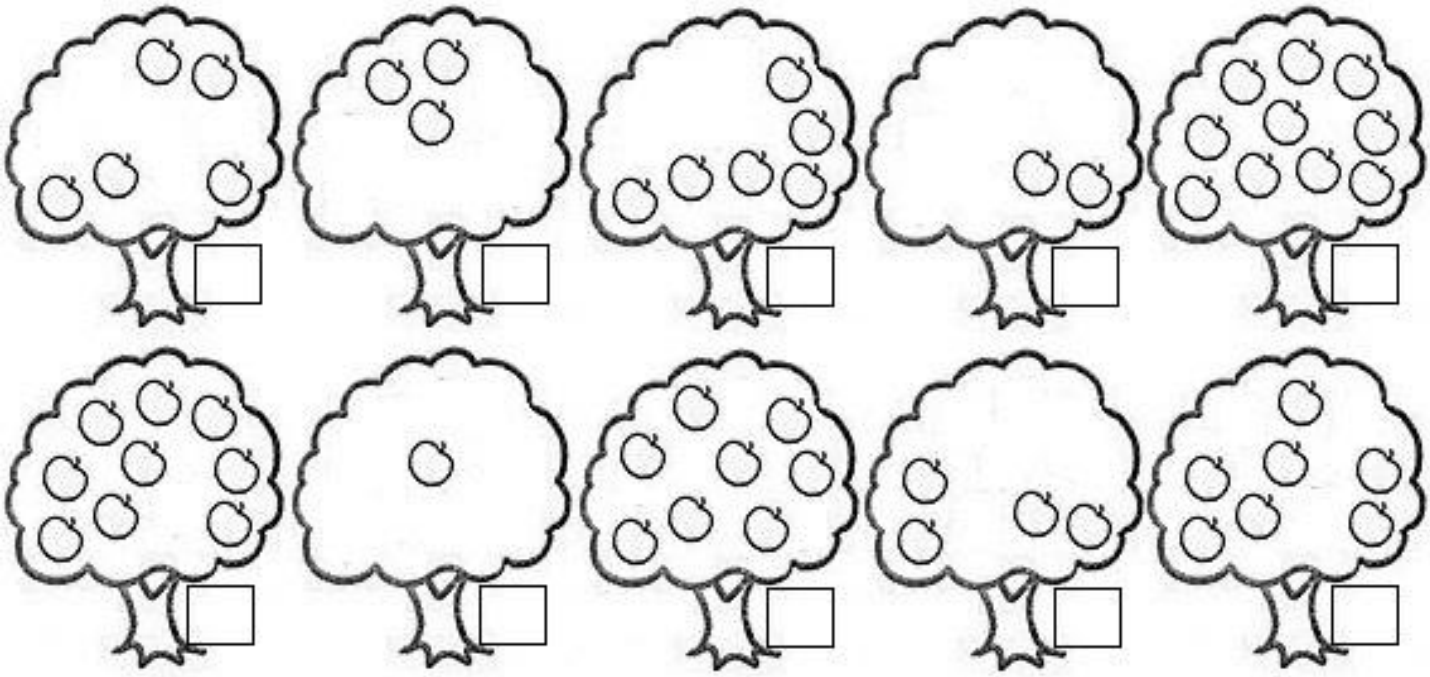

Ağaçtaki elmaların sayılarını ağacın altındaki kutulara yazalım.

Elma sayıları kadar alttaki kutuları boyayalım.

| | | | | |
|---|---|---|---|---|
| 4 | 7 | 2 | 5 | 9 |
| | | | | |

| | | | | |
|---|---|---|---|---|
| 1 | 6 | 10 | 8 | 3 |
| | | | | |